Step 1 Bar Modelling for Multiplication

Picture	Bar	Calculation and Solution
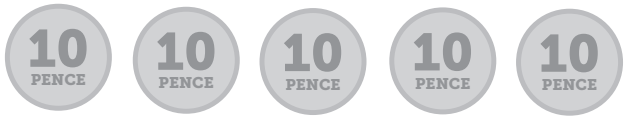		☐ x 10 = ☐ There is ☐ p altogether.
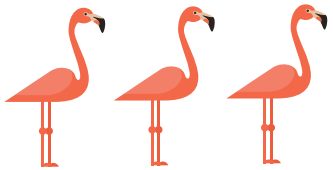		☐ x ☐ = ☐ The flamingos have ☐ legs in total.
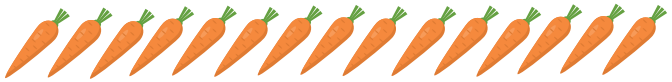		There are ☐ carrots in the field.
	12 2 2 2	
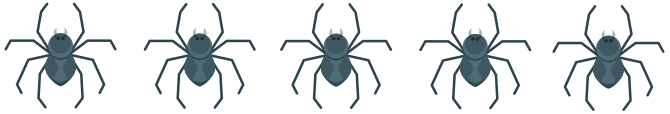		

© Herts for Learning Ltd - 2018

Herts for Learning
ESSENTIALmaths