How Many Thousands, Hundreds, Tens and Ones?

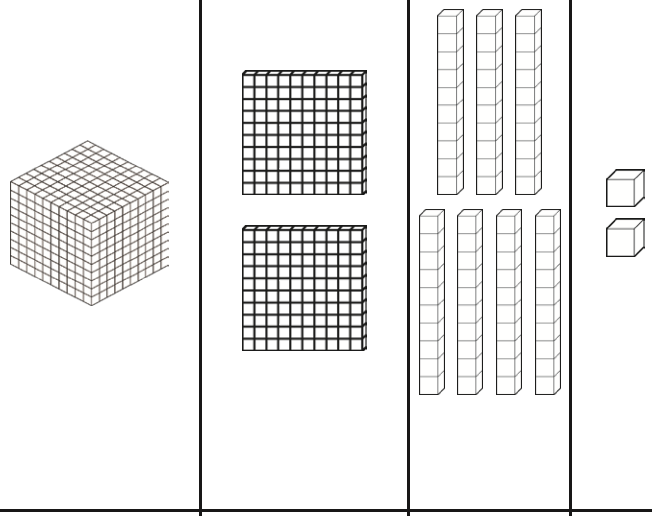

thousands	hundreds	tens	ones

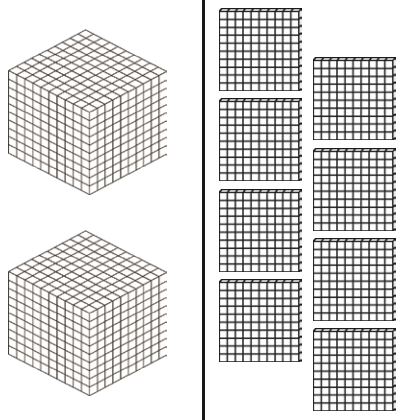

thousands	hundreds	tens	ones

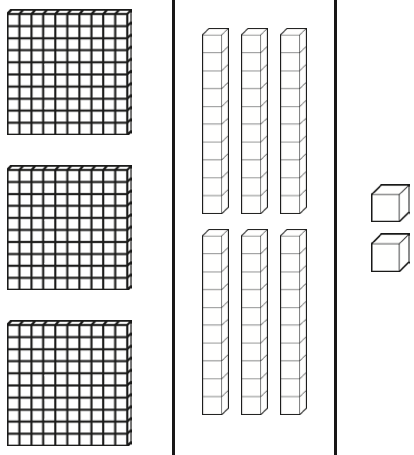

thousands	hundreds	tens	ones

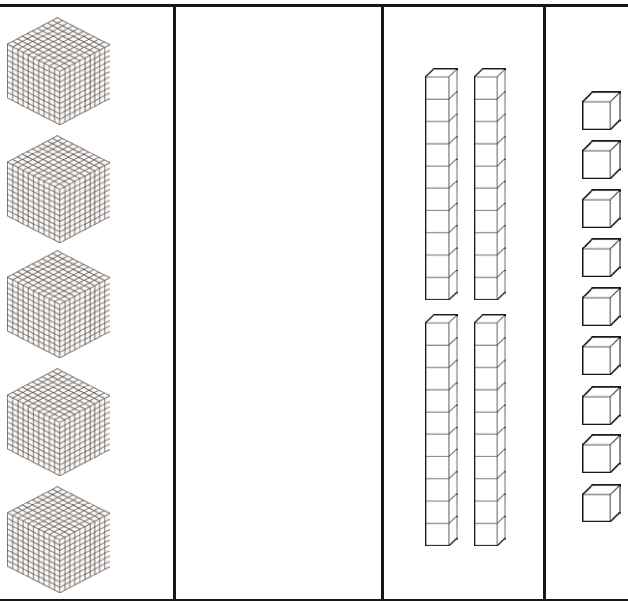

thousands	hundreds	tens	ones

visit twinkl.com

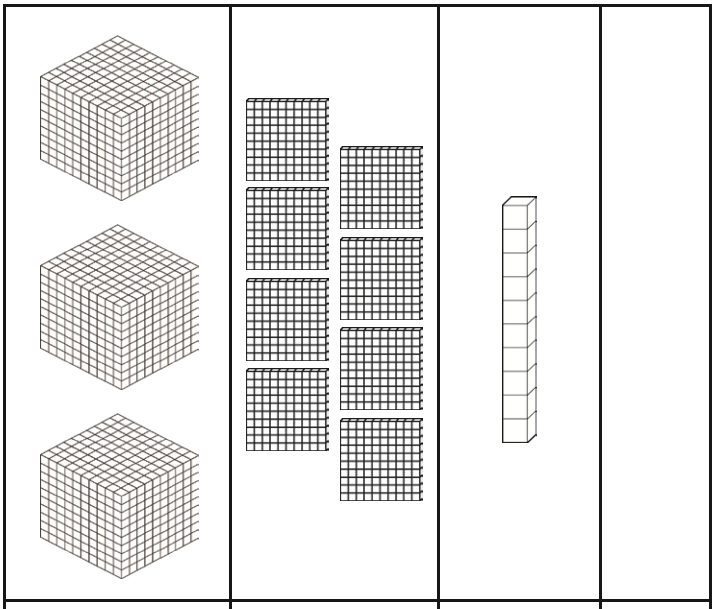

thousands	hundreds	tens	ones

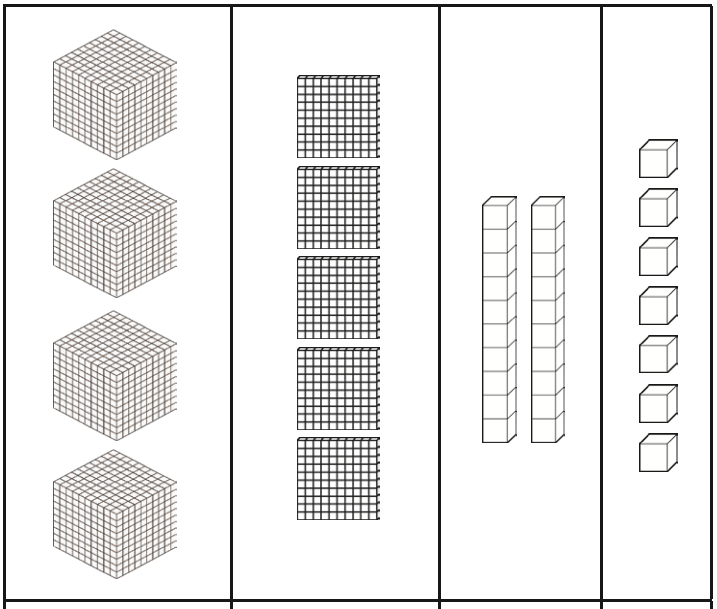

thousands	hundreds	tens	ones

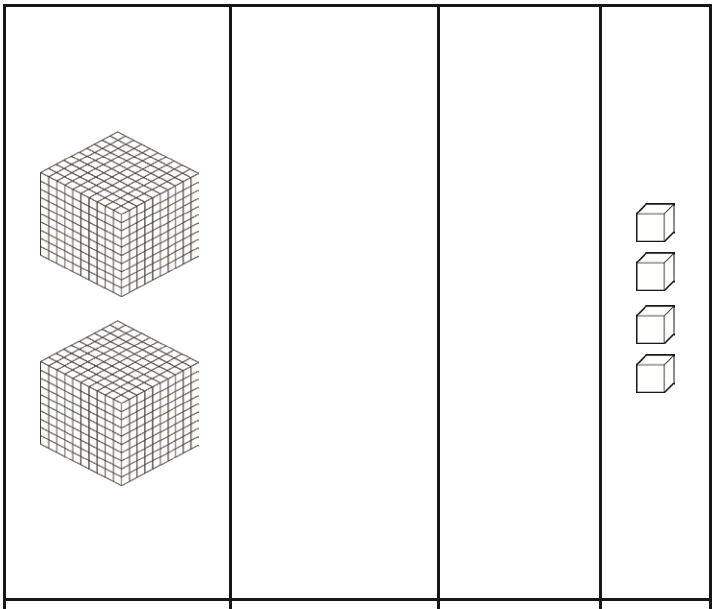

thousands	hundreds	tens	ones
	4	3	

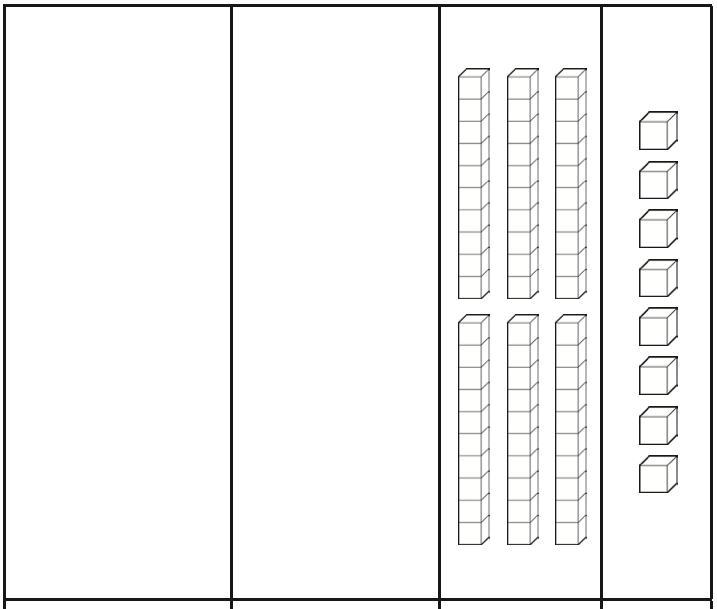

thousands	hundreds	tens	ones
1	0		

How Many Thousands, Hundreds, Tens and Ones? **Answers**

1. **1 thousands, 2 hundreds, 7 tens and 2 ones**
2. **2 thousands, 8 hundreds, 0 tens and 6 ones**
3. **0 thousands, 3 hundreds, 6 tens and 2 ones**
4. **5 thousands, 0 hundreds, 4 tens and 9 ones**
5. **3 thousands, 8 hundreds, 1 tens and 0 ones**
6. **4 thousands, 5 hundreds, 2 tens and 7 ones**
7. 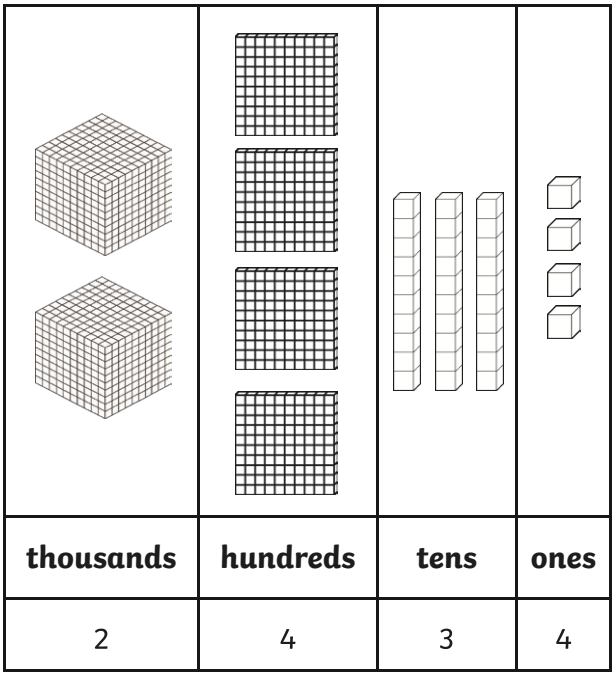

thousands	hundreds	tens	ones
2	4	3	4

8. 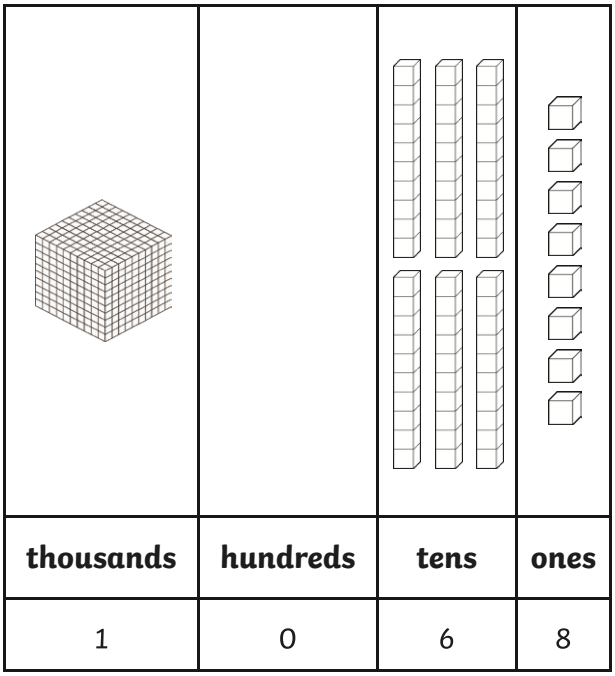

thousands	hundreds	tens	ones
1	0	6	8